NAME _____ DATE _____ PERIOD _____

6-1 Practice

Graphing Systems of Equations

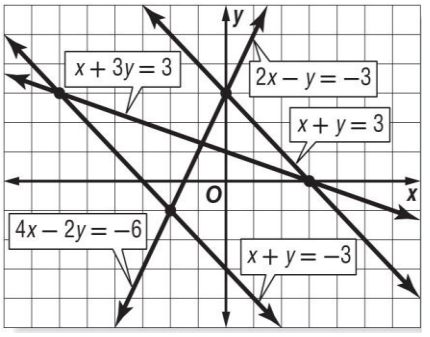

Use the graph at the right to determine whether each system is *consistent* or *inconsistent* and if it is *independent* or *dependent*.

1. $x + y = 3$
$x + y = -3$

2. $2x - y = -3$
$4x - 2y = -6$

3. $x + 3y = 3$
$x + y = -3$

4. $x + 3y = 3$
$2x - y = -3$

Graph each system and determine the number of solutions that it has. If it has one solution, name it.

5.

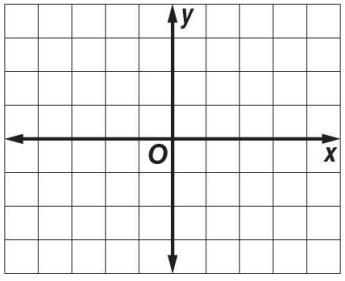

$3x - y = -2$
$3x - y = 0$

6.

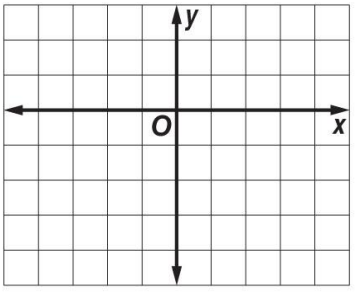

$y = 2x - 3$
$4x = 2y + 6$

7.

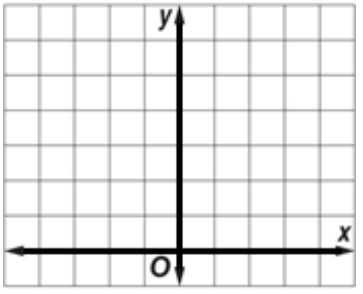

$x + 2y = 3$
$3x - y = -5$

8.

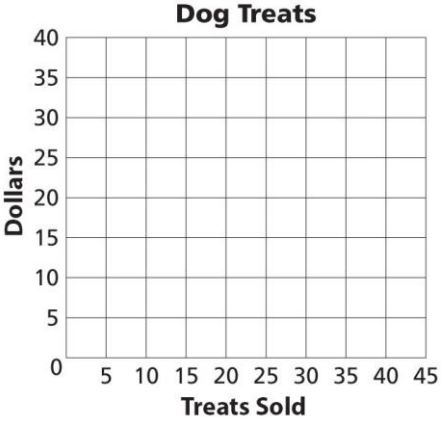

BUSINESS Nick plans to start a home-based business producing and selling gourmet dog treats. He figures it will cost \$20 in operating costs per week plus \$0.50 to produce each treat. He plans to sell each treat for \$1.50.

a. Graph the system of equations $y = 0.5x + 20$ and $y = 1.5x$ where x is the number of treats sold per week.

b. How many treats does Nick need to sell per week to break even?

9.

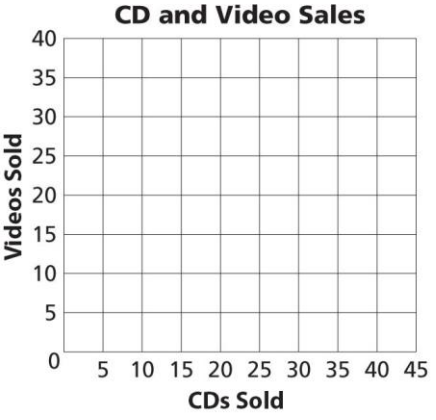

SALES A used book store also started selling used CDs and videos. In the first week, the store sold 40 used CDs and videos, at \$4.00 per CD and \$6.00 per video. The sales for both CDs and videos totaled \$180.00

a. Write a system of equations to represent the situation.

b. Graph the system of equations.

c. How many CDs and videos did the store sell in the first week?